Directions (1-4): In each of the following questions, a series is given with one term missing. Choose the correct alternative from the given ones that will complete the series.

1. 3, 4, 7, 11, 18, 29,?

(1) 31

(2) 39

(3) 43

(4) 47

2. AGMSY, CIOUA, EKQWC, ? , IOUAG, KQWCI

(1) GMSYE

(2) FMSYE

(3) GNSYD

(4) FMYES

3. 975, 864, 753, 642,?

(1) 431

(2) 314

(3) 531

(4) 532

4. 8, 24, 12, ?, 18, 54

(1) 28

(2) 36

(3) 46

(4) 38

5. Ashok's mother was 3 times as old Ashok 5 years ago. After 5 years she will be twice as old as Ashok. How old is Ashok today?

(1) 10 years

(2) 15 years

(3) 20 years

https://previouspaper.in

(4) 25 years

6. M is the son of P. Q is the granddaughter of 0 who is the husband of P. How is M related to O?

(1) Son

(2) Daughter

(3) Mother

(4) Father

7. In a row of boys, Srinath is 7th from the left and Venkat is 12th from the right. If they interchange their positions, Srinath becomes 22nd from the left. How many boys are there in the row?

(1) 19

(2) 31

(3) 33

(4) 34

8. From the given alternative words, select the word which cannot be formed using the letters of the given word: Given: IMPASSIONABLE

(1) IMPASSABLE

(2) IMPOSSIBLE

(3) IMPASSIVE

(4) IMPASSION

9. Only one meaningful word can be formed by rearranging the letter of the given jumbled word. Find out that word.

(1) METAMORPHIC

(2) PHILANTHROPIST

(3) HIPPOCAMPUS

(4) HIPPOPOTAMUS

10. Which number is wrong in the given series?

1, 9, 25, 50, 81

(1) 1

https://previouspaper.in

(2) 25

(3) 50

(4) 81

Directions (11-17): in each of the following questions find the odd word/ letters/number/figure from the given responses.

11.

(1) Room

(2) Chamber

(3) Veranda

(4) Cabin

12.

(1) Mouth ORgan

(2) Electric Guitar

(3) Keyboard

(4) Sonata

13.

(1) A

(2) I

(3) D

(4) E

14.

(1) RNMP

(2) HDCF

(3) RPOQ

(4) HDCF

15.

(1) abcdE

https://previouspaper.in

(2) ifghO

(3) ApqrL

(4) UlmnE

16.

(1) 6243

(2) 2643

(3) 8465

(4) 4867

17.

(1) 49-33

(2) 62-46

(3) 83-67

(4) 70-55

18. Petr walked 8 kms. west and turned right and walked 3 kms. The again he turned right and walked 12 kms. How far is he from the starting point?

(1) 7

(2) 8

(3) 4

(4) 8

19.

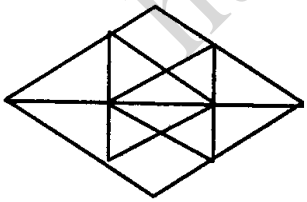

(1) 20

(2) 24

(3) 28

https://previouspaper.in

(4) 32

20. From the given answer figures, select the one in which the question figure is hidden/embedded.

Question Figure:

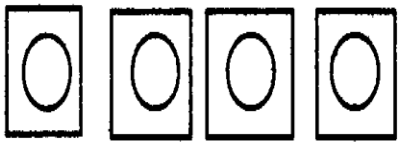

Answer Figure:

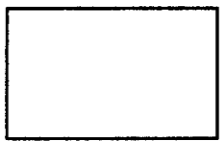

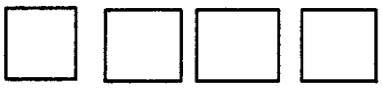

(1) (2) (3) (4)

21. Fish : Scales : : Bear : ?

(1) Feathers

(2) Leaves

(3) Fur

(4) Skin

22. Writer : Pen : : ?

(1) Needle

(2) Artist : : Tailor Brush

(3) Painter

(4) Teacher : Canvas : Class

23. NUMERAL : UEALRMN : : ALGEBRA : ?

(1)LRBAGEA

(2) BARLAGE

(3)LERAGBA

(4) LERABGA

https://previouspaper.in

24. BDAC : FHEG : : NPMO : ?

(1) RQTS

(2) NTRC

(3) TRQS

(4) RTQS

25. FGID : OPQR : : BCDE : ?

(1) KLMJ

(2) KLMN

(3) IUVW

(4) STUW

26. PNLJ : IGLC : : VTRP : ?

(1) QMKI

(2) RSTU

(3) QSRC

(4) RPOM

27. 17 : 60 : : 20 : ?

(1) 57

(2) 69

(3) 81

(4) 93

28. 6 : 64 : : 11 : ?

(1) 144

(2) 169

(3) 121

(4) 124

29. 123 : 4 : : 726 ?

https://previouspaper.in

(1) 23

(2) 26

(3) 14

(4) 12

Directions (30-35): In each of the following questions, find the odd number/letters/word from the given alternatives.

30.

(1) Flute

(2) Violin

(3) Guitar

(4) Sitar

31.

(1) Prod

(2) Sap

(3) Jab

(4) Thrust

32.

(1) JKOP

(2) MNST

(3) CABD

(4) OPWX

33.

(1) CAFD

(2) TSWV

(3) IGLJ

(4) OMRP

34.

https://previouspaper.in

(1) 162

(2) 405

(3) 567

(4) 644

35.

(1) 156

(2) 201

(3) 273

(4) 345

Directions (36-40): In each of the following questions, find the odd number/letters/word from the given alternatives

36.

(1) Ladder

(2) Staircase

(3) Bridge

(4) Escalator

37.

(1) Talking

(2) Walking

(3) Sleeping

(4) Running

38.

(1) DWHS

(2) BYDW

(3) CWFS

(4) EVJQ

39.

https://previouspaper.in

(1) DHLP

(2) TXBF

(3) JNRV

(4) YBEH

40.

(1) 1

(2) 65

(3) 8

(4) 64

Directions (41-44) In each of the following questions a series is given with one/two terms missing. Choose the correct alternative from the given ones that will complete the series.

41. MNOABCPQRDEFST ??

(1) GK

(2) UV

(3) GH

(4) UG

42.

5 9 ? = 84

8 6 4 = 56

7 3 7 = 70

(1) 4

(2) 7

(3) 5

(4) 6

43. 9, 8, 10, 16, 11, ?, 12, 64

(1) 28

(2) 36

https://previouspaper.in

(3) 25

(4) 32

44. 34, 18, 10, ?

(1) 8

(2) 5

(3) 7

(4) 6

45. Find the wrong number in the series. 7, 28, 63, 124, 215, 342

(1) 28

(2) 63

(3) 124

(4) 342

Directions (46-47): In each of the following questions, select the missing number from the given responses.

46.

169	64	81	30
625	?	49	50
1296	576	100	70

(1) 324

(2) 289

(3) 441

(4) 361

47.

1	2	3
4	5	6
7	8	9
27	38	?

https://previouspaper.in

(1) 49

(2) 50

(3) 51

(4) 52

48. The number of road accidents in a city is increasing month by the number of accidents in the month of June.

Month	Jan	Feb	March	April	May	June
No. of accidents	4	8	16	28	44	?

(1) 64

(2) 48

(3) 52

(4) 40

49. If '×' means 'addition' '-' means 'division', '÷' means 'subtraction' and '+' means 'multiplication', then which of the following equations is correct?

(1) 16 + 5 - 10 × 4 ÷ 3 = 9

(2) 16 - 5 × 10 ÷ 4 + 3 = 12

(3) 16 + 5 ÷ 10 × 4 - 3 = 9

(4) 16 × 5 ÷ 10 ÷ 4 - 3 = 19

50. A man starts from a point, walks 8 km towards north, turns right and walks 12 km, turns left and walks 7 km, turn and walks 24 km towards south, turns right and walks 12 km. In which direction is he from the starting point?

(1) North

(2) South

(3) West

(4) East

https://previouspaper.in

ANSWERS:

1	(4)		26	(1)
2	(1)		27	(2)
3	(3)		28	(2)
4	(2)		29	(4)
5	(2)		30	(1)
6	(1)		31	(2)
7	(3)		32	(3)
8	(3)		33	(2)
9	(4)		34	(4)
10	(3)		35	(1)
11	(3)		36	(3)
12	(4)		37	(3)
13	(3)		38	(3)
14	(3)		39	(4)
15	(3)		40	(2)
16	(4)		41	(4)
17	(4)		42	(4)
18	(4)		43	(4)
19	(3)		44	(4)
20	(1)		45	(1)
21	(3)		46	(1)
22	(3)		47	(3)
23	(4)		48	(1)
24	(4)		49	(1)
25	(2)		50	(2)

https://previouspaper.in